2021 WORKSHEET 3

NUMERACY YEAR 2

Answer all the questions in your Mathematics Activity books.

1. Find the correct answer to complete the number sentence of each picture.

a.

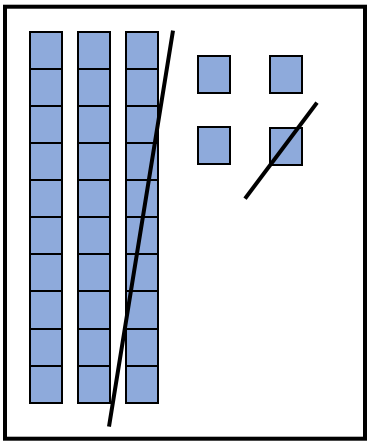

34 – 11 = ____

(1 mark)

b.

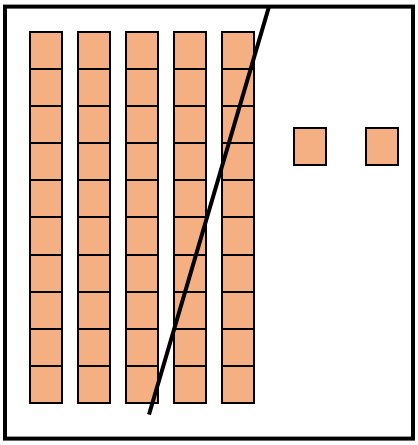

52 – 20 = _____

(1 mark)

2. Find the correct answer of the following questions.

a.

	3	7
–		5

(1 mark)

b.

	8	8
–		6

(1 mark)

3. Write the correct answer in the given space.

a. 5 + 9 = _____

(1 mark)

9 + 5 = _____

(1 mark)

/6